Candle Center - Infinite Geometry

Name_____

Angles and Their Measures

Date_____ Period____

Find the measure of each angle to the nearest degree.

1)

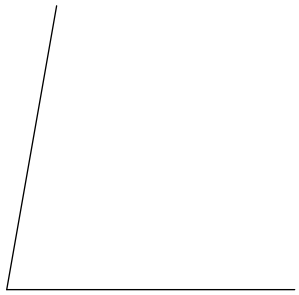

2)

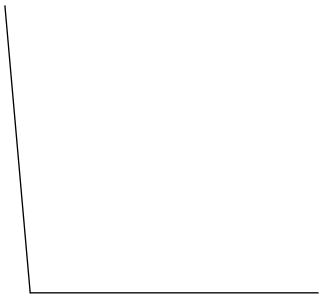

3)

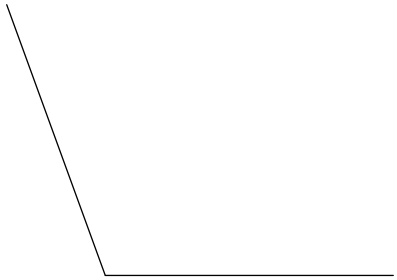

4)

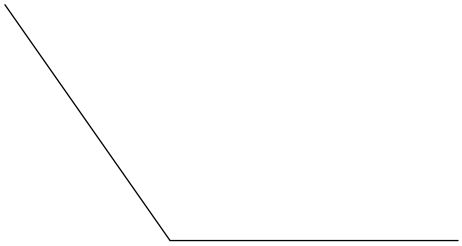

5)

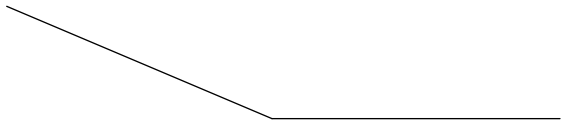

6)

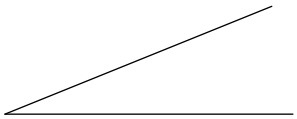

7)

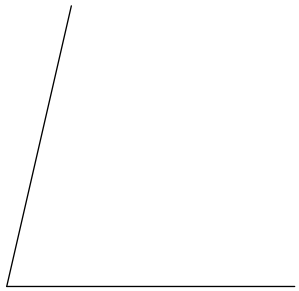

8)

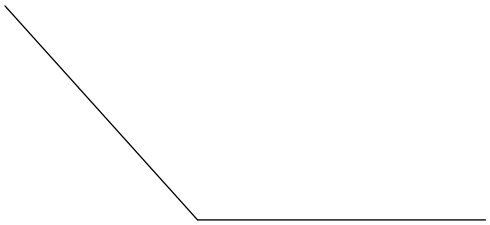

9)

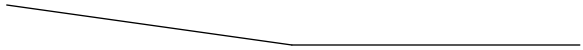

10)

Draw an angle with the given measurement.

11) 90°

12) 70°

13) 120°

14) 105°

15) 31°

16) 166°

17) 144°

18) 53°

Candle Center - Infinite Geometry

Name_____

Angles and Their Measures

Date_____ Period____

Find the measure of each angle to the nearest degree.

1)

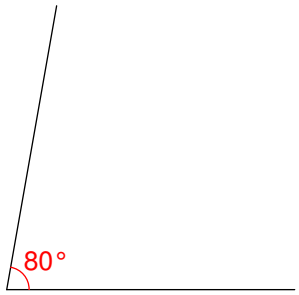

2)

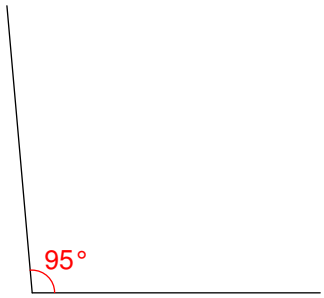

3)

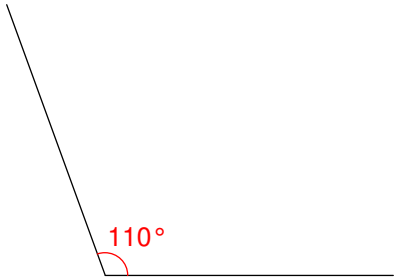

4)

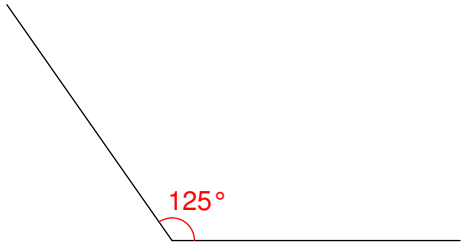

5)

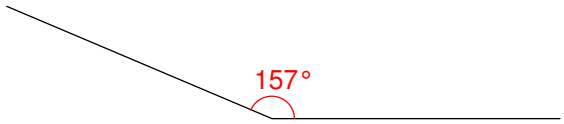

6)

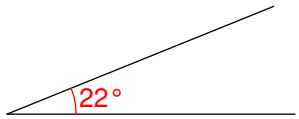

7)

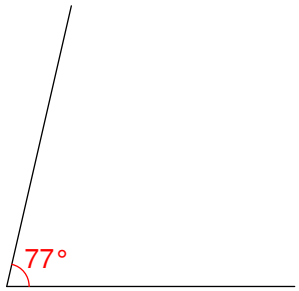

8)

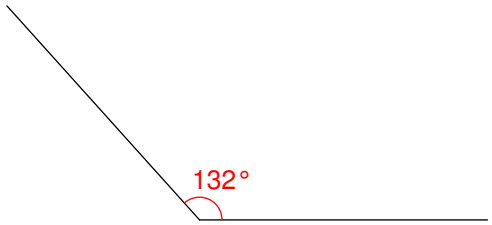

9)

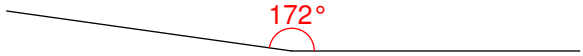

10)

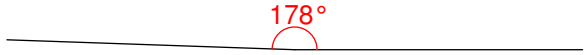

Draw an angle with the given measurement.

11) 90°

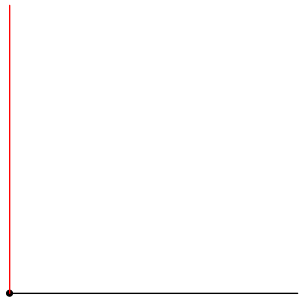

12) 70°

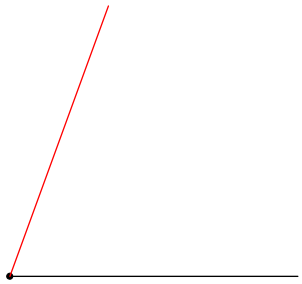

13)

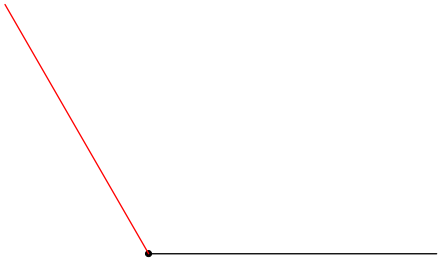

120°

14)

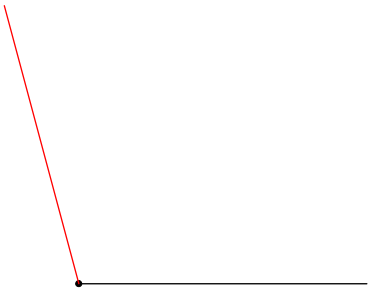

105°

15) 31°

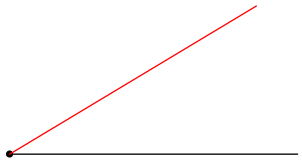

16)

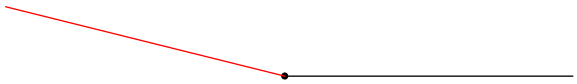

166°

17)

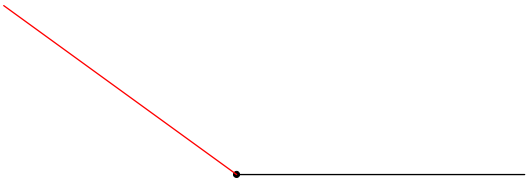

144°

18) 53°

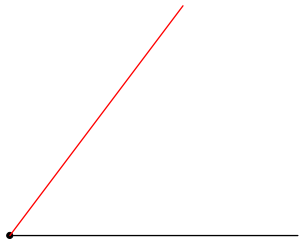